
Ν	þ	m	ءد	. د
1 1	а		IC.	

Sten-h	v-sten	examples	at tar	namath	com/	ouzzles
Sieh-n	у-ыср	examples	allai	iymain		JUZZIES

TANGY TUESDAY™						
PACK LEVEL WEEK						
1 C 5						



TANGY JUESDAY Pack 1

DigiCross · Snake · NumTanga · Kakooma · Equato


Licensed for 2021-22 school year

DIGICROSS

Step-by-step examples at tangmath.com/puzzles

TANGY TUESDAY™						
PACK LEVEL WEEK						
1 C 5						

Complete the crossword by filling in a word that fits each clue.



ACROSS

- 1. 86 is closest to ____ tens
- 5. one of 3 equal parts
- 7. 15 divided into 3 equal groups
- 8. 698 314 = 300 + ____ + 4
- 9. :20 = twenty ____

DOWN

- 2. 376 + 521 = 800 + ____ + 7
- 3. perimeter of rectangle with sides 2 and 5
- 4. 3 groups of 8 = ____ groups of 3
- 6. 4 groups with 5 in each group
- 10. $4 \times 60 = 4 \times 10^{-10}$ tens

TANGY TUESDAY™						
PACK LEVEL WEEK						
1 C 5						

Fill each empty box, in order, combining the numbers from the previous 2 boxes.

16	-6	+11	+3	-1	
					-6
	-20	+21	+16	-6	
+14					
	-28	+36	-30	+20	40

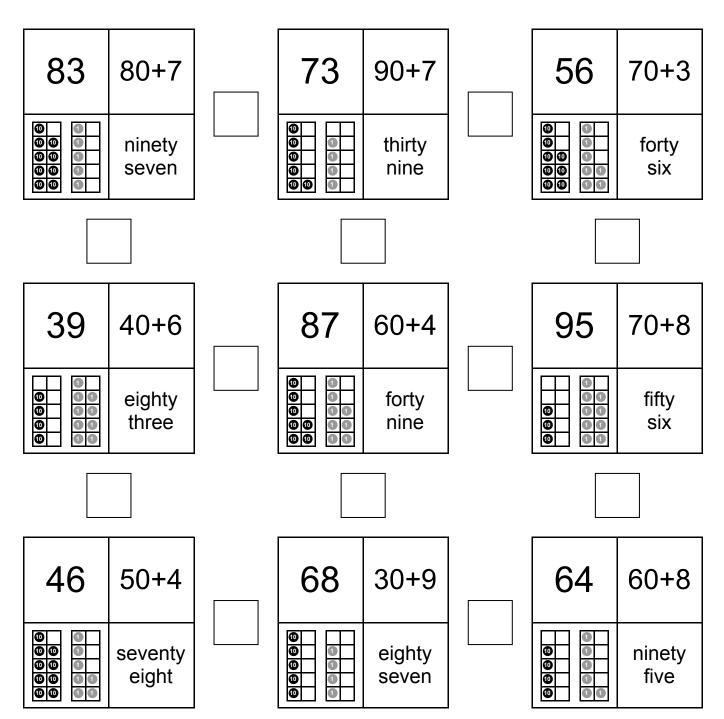
1	+36				+3		+13	
		-6		+9				-33
	+10						+36	
-27				-22		-27		
	+23		+5				-16	5

NUMTANGA

Step-by-step examples at tangmath.com/puzzles

TANGY TUESDAY™						
PACK LEVEL WEEK						
1 C 5						

In each empty box, write the matching value between adjacent cards.

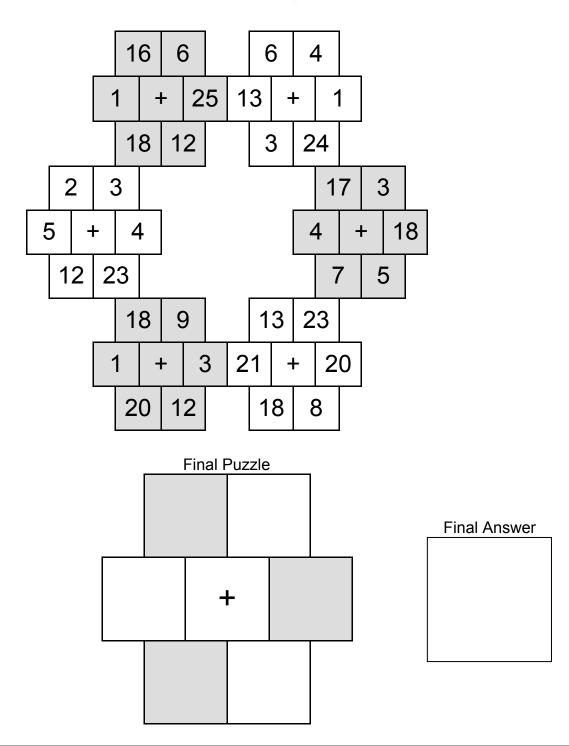


KAKOOMA

Step-by-step examples at tangmath.com/puzzles

TANGY TUESDAY™						
PACK LEVEL WEEK						
1	С	5				

In each group, circle the one number that is the sum of two other numbers. Write the circled numbers in the final puzzle and solve.



TANGY TUESDAY™							
PACK LEVEL WEEK							
1 C 5							

Use each number once to complete the equations. Read equations left to right and top to bottom.

NUMBER BANK							
	1	2 3	4	56	7		
	=		+	8	_	9	
+		=		-		_	
	+	7	_		=		
+		_		=		+	
	+	4	_		=	2	
=		_		_		=	
9	_	1	_	3	Η	5	